AQA

Please write clearly in block capitals.

Centre number | | | | | | Candidate number | | | | |

Surname _____

Forename(s) _____

Candidate signature _____
I declare this is my own work.

GCSE
COMPUTER SCIENCE

Paper 1 Computational thinking and programming skills – VB.NET

Friday 19 May 2023 Afternoon Time allowed: 2 hours

Materials
- There are no additional materials required for this paper.
- You must **not** use a calculator.

Instructions
- Use black ink or black ball-point pen. Use pencil only for drawing.
- Answer **all** questions.
- You must answer the questions in the spaces provided.
- If you need extra space for your answer(s), use the lined pages at the end of this book. Write the question number against your answer(s).
- Do all rough work in this book. Cross through any work you do not want to be marked.
- Questions that require a coded solution must be answered in VB.NET.
- You should assume that all indexing in code starts at 0 unless stated otherwise.

Information
The total number of marks available for this paper is 90.

For Examiner's Use	
Question	Mark
1	
2–3	
4–5	
6–7	
8–9	
10–11	
12	
13–14	
15	
16	
TOTAL	

Advice

For the multiple-choice questions, completely fill in the lozenge alongside the appropriate answer.

CORRECT METHOD ● WRONG METHODS ⊗ ⊙ ≋ ✓

If you want to change your answer you must cross out your original answer as shown. ⊗

If you wish to return to an answer previously crossed out, ring the answer you now wish to select as shown. ⊗

Do not write outside the box

Answer **all** questions.

0 1 **Figure 1** shows an algorithm, represented using pseudo-code, which assigns a different value to four variables.

Figure 1

```
country ← 'United States of America'
state ← 'California'
city ← 'San Francisco'
landmark ← 'Alcatraz Island'
```

0 1 . 1 Define the term **algorithm**.

[2 marks]

_____

_____

_____

0 1 . 2 The variable `x` is assigned a value using the statement:

```
x ← LEN(state)
```

Using **Figure 1**, what is the value of `x`?

Shade **one** lozenge.

[1 mark]

A 1 ⬭

B 5 ⬭

C 10 ⬭

D 12 ⬭

Do not write outside the box

0 1 . 3 What is the result of concatenating the contents of the variables `city` and `landmark` in **Figure 1**?

Shade **one** lozenge.

[1 mark]

A `San Francisco Alcatraz Island` ⬭

B `San Francisco,Alcatraz Island` ⬭

C `San Francisco, Alcatraz Island` ⬭

D `San FranciscoAlcatraz Island` ⬭

0 1 . 4 The subroutine `SUBSTRING` extracts characters from a given string.

For example, `SUBSTRING(3, 5, 'Computing')` would return `put`

The variable `y` is assigned a value using the statement:

```
y ← SUBSTRING(4, 7, landmark)
```

Using **Figure 1**, what is the value of `y`?

Shade **one** lozenge.

[1 mark]

A `Alca` ⬭

B `Atra` ⬭

C `land` ⬭

D `traz` ⬭

Question 1 continues on the next page

Do not write outside the box

Figure 1 has been included again below.

Figure 1

```
country ← 'United States of America'
state ← 'California'
city ← 'San Francisco'
landmark ← 'Alcatraz Island'
```

0 1 . 5 The subroutine `POSITION` finds the first position of a character in a string.

For example, `POSITION('Computing', 'p')` would return `3`

The variable `z` is assigned a value using the statement:

```
z ← POSITION(landmark, 't')
```

Using **Figure 1**, what value is assigned to `z`?

Shade **one** lozenge.

[1 mark]

A `-1` ⬭

B `3` ⬭

C `4` ⬭

D `5` ⬭

6

Do not write outside the box

Turn over for the next question

DO NOT WRITE ON THIS PAGE
ANSWER IN THE SPACES PROVIDED

Do not write outside the box

0 2 **Figure 2** shows an algorithm that uses integer division which has been represented using pseudo-code.

- Line numbers are included but are not part of the algorithm.

Figure 2

```
1   again ← True
2   WHILE again = True
3      a ← USERINPUT
4      IF a > 0 THEN
5         counter ← 0
6         WHILE a > 0
7            a ← a DIV 3
8            counter ← counter + 1
9         ENDWHILE
10     ELSE
11        again ← False
12     ENDIF
13     OUTPUT a
14  ENDWHILE
```

Integer division is the number of times one integer divides into another, with the remainder ignored.

For example:

- `14 DIV 5` evaluates to `2`
- `25 DIV 3` evaluates to `8`

0 2 . 1 Where is iteration **first** used in the algorithm in **Figure 2**?

Shade **one** lozenge.

[1 mark]

A Line number 2 ⬭

B Line number 4 ⬭

C Line number 6 ⬭

D Line number 11 ⬭

Do not write outside the box

0 2 . 2 In the algorithm in **Figure 2**, what will be output when the user input is `10`?

Shade **one** lozenge.

[1 mark]

A `0` ⬭

B `1` ⬭

C `2` ⬭

D `4` ⬭

0 2 . 3 In the algorithm in **Figure 2**, what is the largest possible value of the variable `counter` when the user input is `36`?

Shade **one** lozenge.

[1 mark]

A `0` ⬭

B `2` ⬭

C `4` ⬭

D `5` ⬭

0 3 Explain **one** advantage of the structured approach to programming.

[2 marks]

_____

_____

_____

_____

5

Do not write outside the box

0 4 **Figure 3** shows a program written in VB.NET that calculates the area of a rectangle or the volume of a box from the user inputs.

Figure 3

```
Function calculate(width As Integer, length As Integer,
height As Integer) As Integer
   If height = -1 Then
      Return width * length
   Else
      Return width * length * height
   End If
End Function

Sub Main()
   Dim numOne, numTwo, numThree, answer As Integer
   Console.Write("Enter width: ")
   numOne = Console.ReadLine()
   Console.Write("Enter length: ")
   numTwo = Console.ReadLine()
   Console.Write("Enter height, -1 to ignore:")
   numThree = Console.ReadLine()

   answer = calculate(numOne, numTwo, numThree)

   If numThree = -1 Then
      Console.WriteLine($"Area {answer}")
   Else
      Console.WriteLine($"Volume {answer}")
   End If
End Sub
```

0 4 . 1 Complete the trace table using the program in **Figure 3**.

[3 marks]

numOne	numTwo	numThree	Final output
5	6	-1	
10	4	0	
3	5	10	

Do not write outside the box

0 4 . 2 Describe **one** way that the program in **Figure 3** could be made more robust.

[1 mark]

Turn over for the next question

Do not write outside the box

0 5

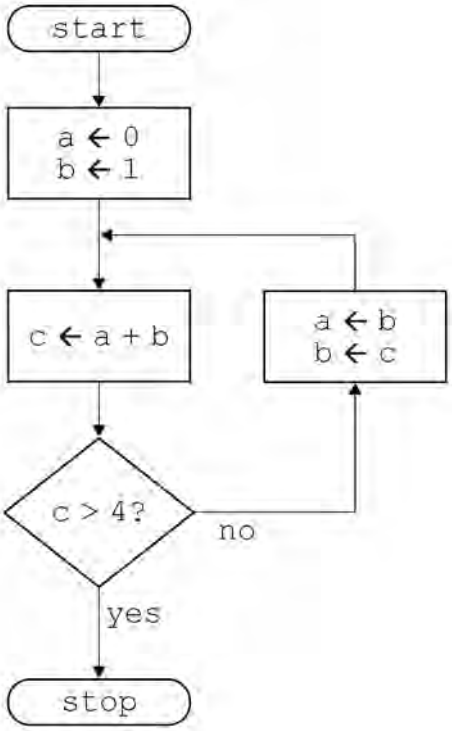

Figure 4

Figure 4 shows an algorithm presented as a flowchart.

Complete the trace table for the algorithm in **Figure 4**.

You may not need to use all the rows in the table.

[3 marks]

a	b	c

7

Do not write outside the box

Turn over for the next question

DO NOT WRITE ON THIS PAGE
ANSWER IN THE SPACES PROVIDED

Do not write outside the box

0 6 **Figure 5** shows an algorithm represented using pseudo-code.

The algorithm is for a simple authentication routine.

The pseudo-code uses a subroutine `getPassword` to check a username:

- If the username exists, the subroutine returns the password stored for that user.
- If the username does not exist, the subroutine returns an empty string.

Parts of the algorithm are missing and have been replaced with the labels L1 to L4.

Figure 5

```
login ← False
REPEAT
   username ← ''
   WHILE username = ''
      OUTPUT 'Enter username: '
      username ← L1
   ENDWHILE
   password ← ''
   WHILE password = ''
      OUTPUT 'Enter password: '
      password ← USERINPUT
   ENDWHILE
   storedPassword ← getPassword( L2 )
   IF storedPassword = L3 THEN
      OUTPUT ' L4 '
   ELSE
      IF password = storedPassword THEN
         login ← True
      ELSE
         OUTPUT 'Try again.'
      ENDIF
   ENDIF
UNTIL login = True
OUTPUT 'You are now logged in.'
```

Do not write outside the box

Figure 6

-1	OUTPUT	0
username	True	SUBROUTINE
1	User not found	''
USERINPUT	password	Wrong password

State the items from **Figure 6** that should be written in place of the labels in the algorithm in **Figure 5**.

You will not need to use all the items in **Figure 6**.

[4 marks]

L1 _____

L2 _____

L3 _____

L4 _____

Turn over for the next question

Do not write outside the box

0 7 A theme park charges £15 per person for a daily ticket. If there are six or more people in a group, the group is given a £5 discount.

Write a VB.NET program to calculate the total charge for a group of people visiting the theme park.

The program must:
- get the user to enter the number of people in a group
- calculate the total charge by:
  - charging £15 per person
  - reducing the total charge by £5 if there are six or more people
- output the total charge.

You **should** use meaningful variable name(s) and VB.NET syntax in your answer.

The answer grid below contains vertical lines to help you indent your code.

[6 marks]

10

Do not write outside the box

0 8

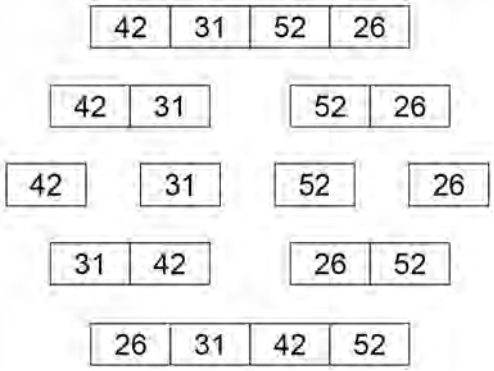

Figure 7

Figure 7 shows a merge sort being carried out on a list.

Explain how the merge sort algorithm works.

[4 marks]

Do not write outside the box

0 9 **Figure 8** shows an algorithm, written using pseudo-code, that uses a `RECORD` data structure for storing information about a film.

Each record stores four pieces of information about a film:
- film title
- certificate (eg 12A, PG)
- year the film was made
- if the film is currently being shown at a cinema.

There are records for three films and these films are stored alphabetically in an array called `filmCollection`.

The pseudo-code outputs the title of the newest of the three films.

- Part of the algorithm has been replaced by the label L1.

Figure 8

```
RECORD Film
   title : String
   certificate : String
   year : Integer
   beingShown : Boolean
ENDRECORD

hulk ← Film('Hulk', '12A', 2005, False)
ironMan ← Film('Iron Man', '12A', 2008, False)
antMan ← Film('Ant-Man', '12A', 2015, False)
filmCollection ← [antMan, hulk, ironMan]
year ← 0
position ← 0

FOR i ← 0 TO L1
   IF filmCollection[i].year > year THEN
      year ← filmCollection[i].year
      position ← i
   ENDIF
ENDFOR

OUTPUT filmCollection[position].title, ' is the
newest film'
```

Do not write outside the box

0 9 . 1 How many different values can the field `beingShown` have?

Shade **one** lozenge.

[1 mark]

A 2

B 3

C 128

D 256

0 9 . 2 Which assignment statement changes the year the film *Hulk* was made to 2003?

Shade **one** lozenge.

[1 mark]

A `hulk.year ← 2003`

B `filmCollection[0].year ← 2003`

C `Film(year) ← 2003`

D `hulk(year) ← 2003`

0 9 . 3 What should the label L1 in **Figure 8** be replaced by?

Shade **one** lozenge.

[1 mark]

A `3`

B `LEN(filmCollection)`

C `LEN(filmCollection) - 1`

D `Position`

0 9 . 4 Write a pseudo-code statement that updates the `antMan` record to show that the film is currently being shown at the cinema.

[1 mark]

_____

8

Do not write outside the box

1 0 **Figure 9** shows an algorithm, represented in pseudo-code, used to display students' test scores. The algorithm does not work as expected and the teacher wants to find the error.

The algorithm should display three test scores for each student:

- Natalie has results of 78, 81 and 72
- Alex has results of 27, 51 and 54
- Roshana has results of 52, 55 and 59.

- Line numbers are included but are not part of the algorithm.

Figure 9

```
1   names ← ['Natalie', 'Alex', 'Roshana']
2   scores ← [78, 81, 72, 27, 51, 54, 52, 55, 59]
3   count ← 0
4   FOR i ← 0 TO 2
5      person ← names[i]
6      OUTPUT 'Student: ', person
7      FOR j ← 0 TO 1
8         OUTPUT j + 1
9         result ← scores[i * 3 + j]
10        OUTPUT result
11        count ← count + 1
12     ENDFOR
13  ENDFOR
```

1 0 . 1 Complete the trace table for the algorithm shown in **Figure 9**.

You may not need to use all the rows in the table.

[5 marks]

count	i	person	j	result

Do not write outside the box

1 0 . 2 How could the error in the algorithm in **Figure 9** be corrected?

Shade **one** lozenge.

[1 mark]

A Change line number 3 to: `count ← -1` ⬭

B Change line number 4 to: `FOR i ← 1 TO 4` ⬭

C Change line number 7 to: `FOR j ← 0 TO 2` ⬭

D Change line number 9 to: `result ← scores[j * 3 + i]` ⬭

Turn over for the next question

Do not write outside the box

1 1 **Figure 10** shows part of an algorithm that has been written in pseudo-code.

There is an error in the algorithm.

The algorithm should:
- get the start year and end year from the user
- check that the start year is before the end year
- check that the start year is before 2000
- calculate the difference between the two years after a valid start year has been entered.

- Line numbers are included but are not part of the algorithm.

Figure 10

```
1   validChoice ← False
2   REPEAT
3      difference ← -1
4      OUTPUT 'Enter a start year '
5      startYear ← USERINPUT
6      OUTPUT 'Enter an end year '
7      endYear ← USERINPUT
8      IF startYear ≥ endYear THEN
9         OUTPUT 'Start year must be before end year'
10     ELSE
11        IF startYear < 2000 THEN
12           OUTPUT 'Start year must be before 2000'
13        ELSE
14           validChoice ← True
15        ENDIF
16     ENDIF
17  UNTIL validChoice = True
18  difference ← endYear - startYear
19  OUTPUT difference
```

Do not write outside the box

1 1 . 1 **Table 1** shows three tests used to check the algorithm in **Figure 10**.

Complete the table to show what the values of the `validChoice` and `difference` variables would be for the given test data.

[4 marks]

Table 1

Test type	**Test data**		`validChoice`	`difference`
Normal	`startYear`	`1995`		
	`endYear`	`2010`		
Erroneous	`startYear`	`2015`		
	`endYear`	`2000`		
Boundary	`startYear`	`2000`		
	`endYear`	`2023`		

1 1 . 2 The algorithm in **Figure 10** contains a logic error on **line 11**.

Describe how the error on **line 11** can be corrected.

[1 mark]

_____

_____

11

Turn over for the next question

Do not write outside the box

1 2 . 1 **Figure 11** shows a binary search algorithm that has been programmed in VB.NET.

Figure 11

```
Dim animals As string() = {"cat", "dog", "hippo",
"llama", "ox", "rat", "tiger", "wolf"}
Console.Write("What animal would you like to find? ")
Dim animalToFind As string = Console.ReadLine()
Dim validAnimal As Boolean = False
Dim start As Integer = 0
Dim finish As Integer = animals.Length - 1
While validAnimal = False And start <= finish
   Dim mid As Integer = (start + finish) \ 2
   If animals(mid) = animalToFind Then
      validAnimal = True
   ElseIf animalToFind > animals(mid) Then
      start = mid + 1
   Else
      finish = mid - 1
   End If
End While
Console.WriteLine(validAnimal)
```

Complete the trace table for the program in **Figure 11** if the user input is `wolf`

Part of the table has already been filled in.

You may not need to use all the rows in the table.

[4 marks]

animalToFind	**validAnimal**	**start**	**finish**	**mid**
wolf	False	0	7	3

Do not write outside the box

1 2 . 2 **Figure 12** shows a line of VB.NET code that creates an array of fruit names.

Figure 12

```
Dim fruits() As String = {"banana", "apple", "orange",
                          "pear", "grape", "pineapple"}
```

Extend the program in **Figure 12**. Your answer must be written in VB.NET.

The program should get the user to enter a word and perform a **linear** search on the array `fruits` to find if the word is in the array or not.

The program should:

- ask the user what word they would like to find
- output the message `True` if the word is found
- output the message `False` if the word is not found.

You must write your own linear search routine and **not** use any built-in search function available in VB.NET.

You **should** use meaningful variable name(s) and VB.NET syntax in your answer.

The answer grid below contains vertical lines to help you indent your code.

[7 marks]

```
Dim fruits() As String = {"banana", "apple", "orange",
                          "pear", "grape", "pineapple"}
```

Question 12 continues on the next page

Do not write outside the box

1 2 . 3 State why a binary search cannot be used on the array `fruits`

[1 mark]

Do not write outside the box

1 2 . 4 **Figure 13** shows an algorithm, represented using pseudo-code, that should display currency names in reverse alphabetical order, starting with `yen`.

There are errors in the logic of the algorithm.

- Line numbers are included but are not part of the algorithm.

Figure 13

```
1   SUBROUTINE diffCurrencies(currencies)
       currencies ← ['baht', 'dollar', 'euro',
2                    'koruna', 'lira', 'rand',
                     'rupee', 'yen']
3      RETURN currencies[x]
4   ENDSUBROUTINE
5
6   FOR i ← 8 TO 0 STEP 1
7      OUTPUT(diffCurrencies(i))
8   ENDFOR
```

Rewrite **line 1** and **line 6** from **Figure 13** to make the algorithm work as intended.

[3 marks]

Line 1 _____

_____

Line 6 _____

_____

15

Turn over for the next question

Do not write outside the box

1 3 A programmer is writing a game. The game uses a 3 x 3 grid containing nine squares.

Figure 14

	A	B	C
1			
2			
3			X

In the game, a square on the grid is referred to by a letter and a number.
For example, square **C3** in **Figure 14** contains an X.

Figure 15 shows part of a VB.NET program that checks the grid reference entered by a player.
The grid reference is valid if:
- there are exactly two characters
- the first character entered is A, B or C
- the second character entered is 1, 2 or 3.

Figure 15

```
Dim check As Boolean = False
While check = False
   Dim square As String = ""
   While square.Length <> 2
      Console.Write("Enter grid reference (eg C2): ")
      square = Console.ReadLine()
      square = square.ToUpper()
   End While
```

The VB.NET function `ToUpper()` converts letters into uppercase, eg `b1` would be converted to `B1`

Extend the program from **Figure 15** so it completes the other checks needed to make sure a valid grid reference is entered.

Your extended program must:
- use the variable `check`
- repeat the following steps until a valid grid reference is entered:
  - get the user to enter a grid reference
  - output an appropriate message if the grid reference entered is not valid.

You **should** use meaningful variable name(s) and VB.NET syntax in your answer.

The answer grid contains vertical lines to help you indent your code.

[6 marks]

Do not write outside the box

```
Dim check As Integer = False
While check = False
    Dim square As String = ""
    While square.Length <> 2
        Console.Write("Enter grid reference (eg C2): ")
        square = Console.ReadLine()
        square = square.ToUpper()
    End While
End While
```

Do not write outside the box

1 4 50 students have voted for the music genre they like best.

Figure 16 shows an **incomplete** algorithm, represented using pseudo-code, designed to output the highest or lowest results of the vote.

The programmer has used a two-dimensional array called `results` to store the genre and the number of votes for each genre.

Parts of the algorithm are missing and have been replaced with the labels L1 to L3.

Figure 16

```
SUBROUTINE showResults(method, numberOfGenres)
   results ← [['Pop', 'Post-Punk', 'Techno', 'Metal',
               'Dance'], ['7', '19', '14', '1', '9']]
   pos ← 0
   high ← -1
   IF method = 'HIGHEST' THEN
      FOR i ← 0 TO numberOfGenres - 1
         Votes ← STRING_TO_INT(results[ L1 ][i])
         IF votes > high THEN
            high ← votes
            pos ← L2
         ENDIF
      ENDFOR
   ELSE
      OUTPUT 'not yet working'
   ENDIF
   IF high ≠ -1 THEN
      OUTPUT results[0][pos], ' with ', results[1][pos]
   ENDIF
ENDSUBROUTINE

OUTPUT 'Show the genre with the HIGHEST or LOWEST number
of votes? '
method ← USERINPUT
showResults( L3 , 5)
```

Do not write outside the box

State what should be written in place of the labels L1 to L3 in the algorithm in **Figure 16**.

[3 marks]

L1 _____

L2 _____

L3 _____

9

Turn over for the next question

Do not write outside the box

1 5 A group of people have a meal in a restaurant. Instead of one person paying for the whole meal, each person will pay for what they eat.

Write a VB.NET program that asks each person in the group how much they are paying towards the meal and works out when the bill is fully paid. Each person can pay a different amount.

The program should:

- get the user to enter the total amount of the bill
- get a person to enter how much they are paying towards the bill
- subtract the amount entered from the bill:
  - if the amount left to pay is more than `0`, output how much is left to pay and repeat until the amount left to pay is `0` or less
  - if the amount left to pay is `0`, then output the message `Bill paid`
  - if the amount left to pay is less than `0`, then output the message `Tip is` and the difference between the amount left to pay and `0`

You **should** use meaningful variable name(s) and VB.NET syntax in your answer.

The answer grid below contains vertical lines to help you indent your code.

[8 marks]

Do not write outside the box

8

Do not write outside the box

1 6 Question **16** is about a dice game played against a computer.

The aim of the game is to get as close to a score of 21 as you can, without going over 21. If your score goes over 21 then you lose.

The player's score starts at 0.

For each turn:

- two dice (each numbered from 1 to 6) are rolled
- the total of the two dice rolls is added to the player's score
- the value of each dice and the player's new total score is output
- if the current score is less than 21, the player is asked if they would like to roll the dice again: if the player says yes, they get another turn; otherwise, the game ends.

At the end of the game, the program should work as follows:

- if the final score is 21, output a message to say the player has won
- if the final score is greater than 21, output a message to say the player has lost
- if the final score is less than 21, the program generates a random number between 15 and 21 inclusive:
  - if this random number is greater than the player's final score, output a message to say the player has lost
  - otherwise, output a message to say the player has won.

Figure 17 shows the output of a program that plays this dice game.

Figure 17

```
Roll 1: 1
Roll 2: 4
Current score: 5
Would you like to roll again? yes

Roll 1: 1
Roll 2: 6
Current score: 12
Would you like to roll again? yes

Roll 1: 1
Roll 2: 2
Current score: 15
Would you like to roll again? yes

Roll 1: 6
Roll 2: 1
Current score: 22
You lost!
```

Write a VB.NET program to simulate this game.

The first line has been written for you in the answer grid.

Do not write outside the box

The dice rolls are carried out by the program generating random numbers between 1 and 6. You will need to use the VB.NET function `r.Next(a, b)` which generates a random integer in the range `a` to `b` starting at `a` but finishing one before `b`.

You **should** use meaningful variable name(s) and VB.NET syntax in your answer.

The answer grid below contains vertical lines to help you indent your code.

[11 marks]

```
Dim r As Random = New Random()
```

Do not write outside the box

END OF QUESTIONS

11

Do not write outside the box

There are no questions printed on this page

DO NOT WRITE ON THIS PAGE
ANSWER IN THE SPACES PROVIDED

Do not write outside the box

Question number	Additional page, if required. Write the question numbers in the left-hand margin.

Do not write outside the box

Question number	Additional page, if required. Write the question numbers in the left-hand margin.

Do not write outside the box

Question number	**Additional page, if required.** **Write the question numbers in the left-hand margin.**

Do not write outside the box

Question number	**Additional page, if required.** **Write the question numbers in the left-hand margin.**

Do not write outside the box

There are no questions printed on this page

DO NOT WRITE ON THIS PAGE
ANSWER IN THE SPACES PROVIDED

Copyright information

For confidentiality purposes, all acknowledgements of third-party copyright material are published in a separate booklet. This booklet is published after each live examination series and is available for free download from www.aqa.org.uk.

Permission to reproduce all copyright material has been applied for. In some cases, efforts to contact copyright-holders may have been unsuccessful and AQA will be happy to rectify any omissions of acknowledgements. If you have any queries please contact the Copyright Team.

Copyright © 2023 AQA and its licensors. All rights reserved.